# Math riddle with pictures

3rd class

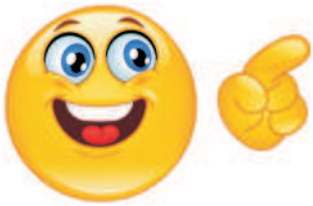

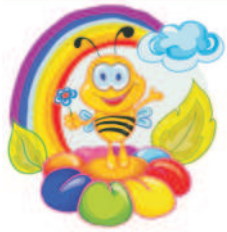

***Each symbol represents one number.***

***Try to solve the calculation correctly.***

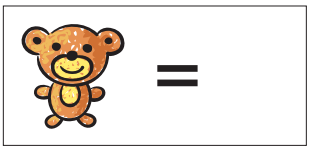

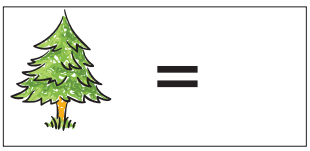

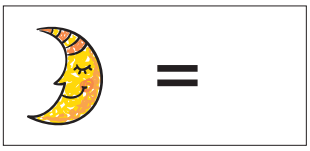

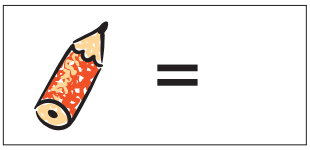

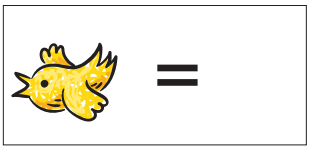

| | | | |
|---|---|---|---|
| | | | 7 |
| - | | | |
| | | 7 | 3 |

| | | | |
|---|---|---|---|
| | 3 | | |
| + | | | 3 |
| | 9 | | |