# Math riddle with pictures

3rd class

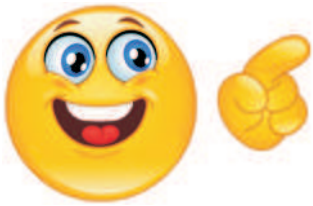

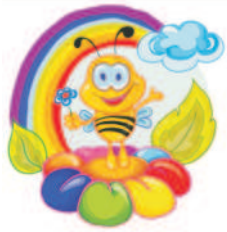

***Each symbol represents one number.***

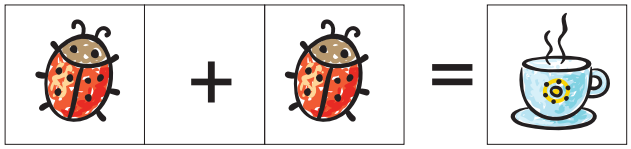

***Try to solve the calculation correctly.***

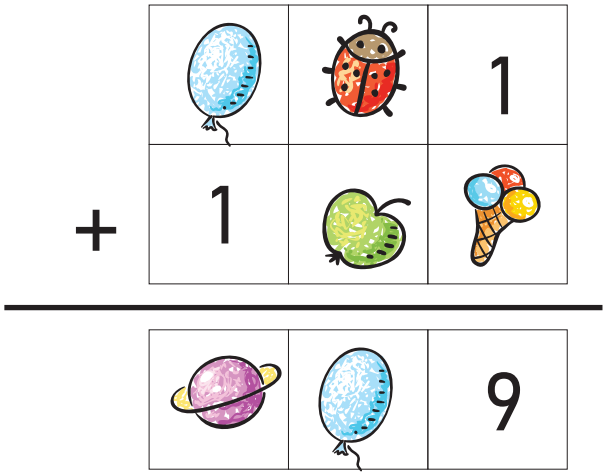


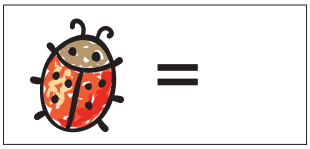

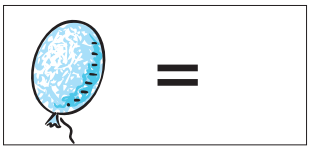

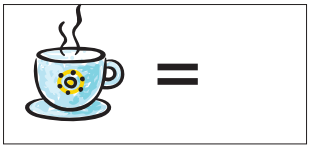

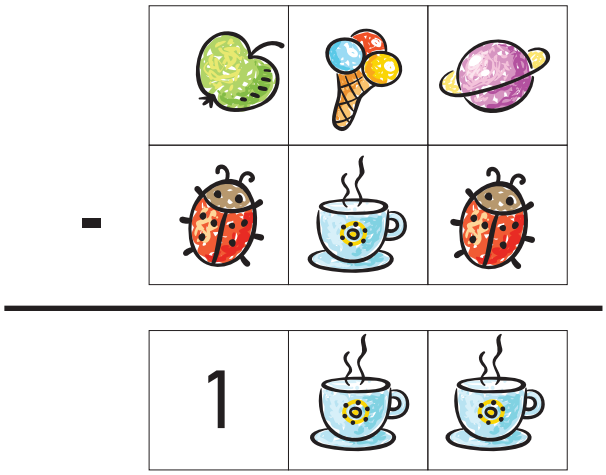


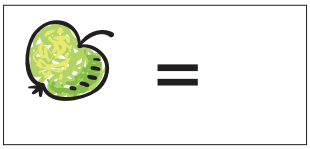

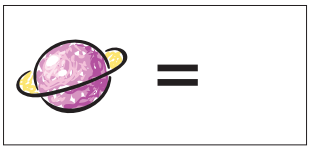

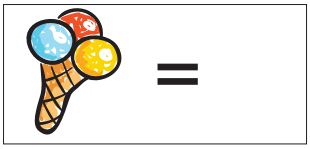