Math online school

Divide every group in two equal parts and fill in the numbers.

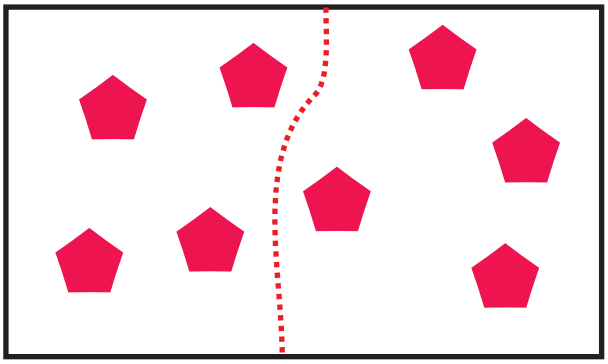

8 = 4 + ☐

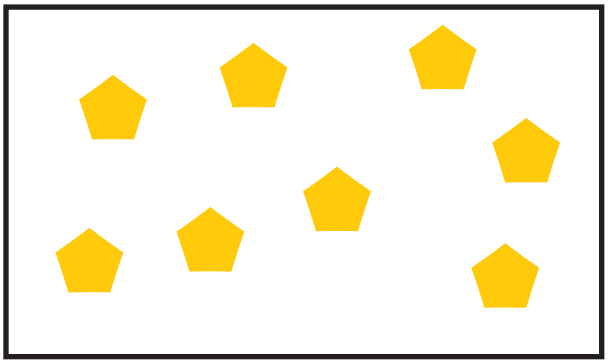

☐ = ☐ + ☐

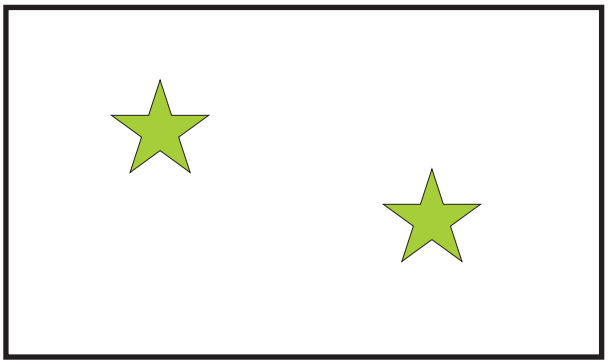

☐ = ☐ + ☐

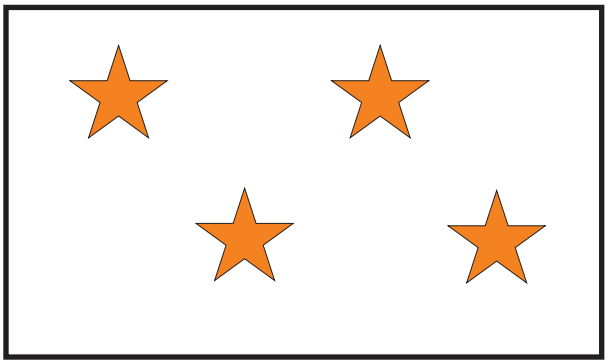

☐ = ☐ + ☐

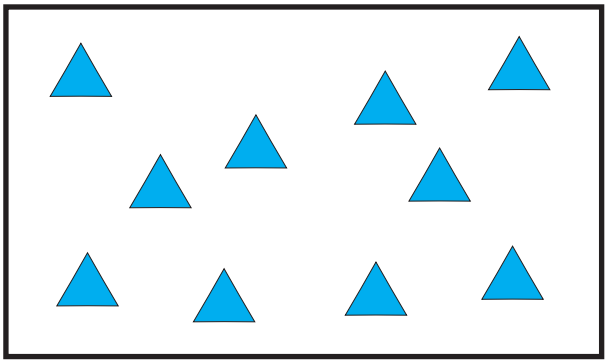

☐ = ☐ + ☐

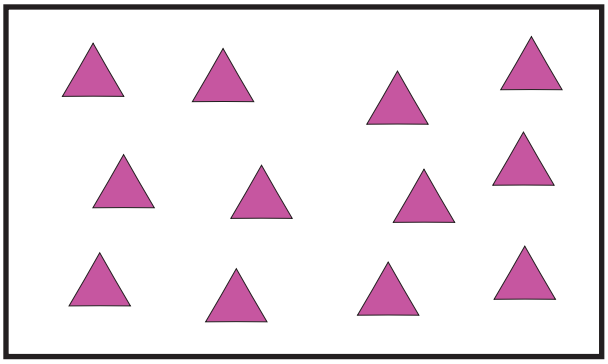

12 = ☐ + ☐